Adición y Sustracción hasta 500

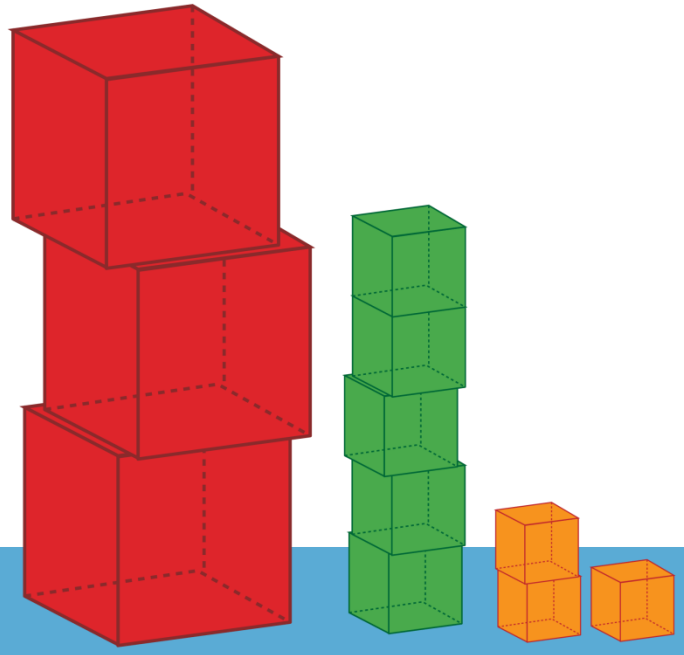

Contenido elaborado por: Loreto Jullian I Modificado por Paola Ramírez G.

CURRÍCULUMENLÍNEA
Recursos para el aprendizaje MINEDUC

Voy a aprender a…

Sumar y restar con la ayuda de los bloques base 10

y me va a servir para…

Aprender a resolver adiciones y sustracciones de manera correcta

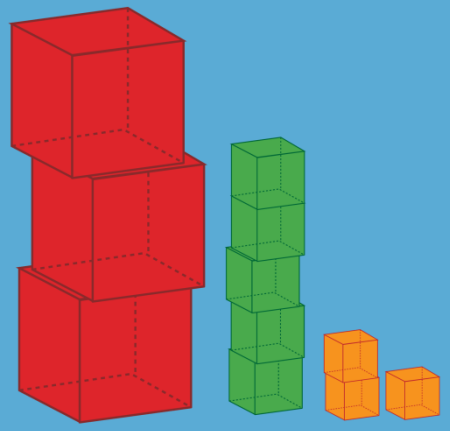

Qué fácil es sumar y restar
con la ayuda de
los bloques base 10…

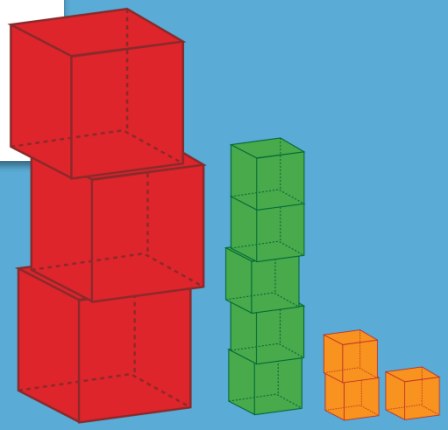

Suma simple hasta 500

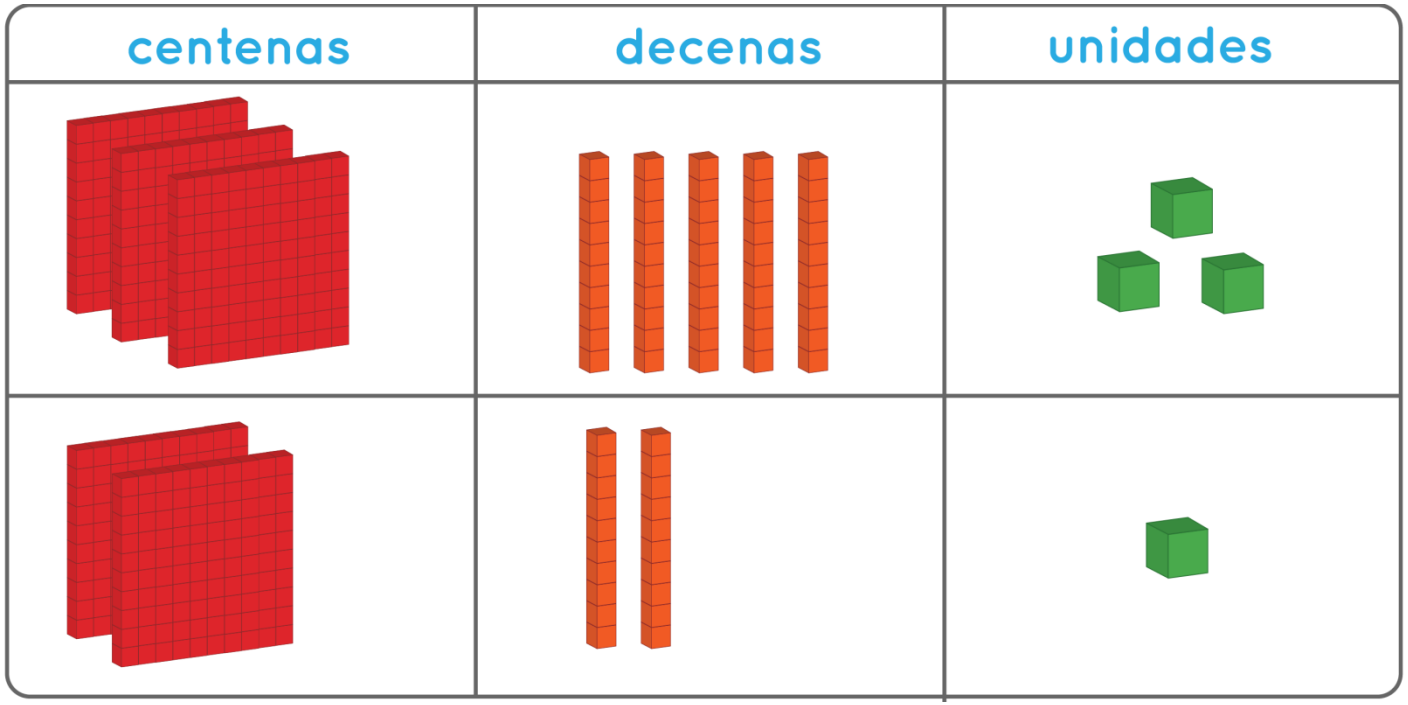

Primero suma las **unidades**

$$\begin{array}{r} 353 \\ +221 \\ \hline 4 \end{array}$$

Suma simple hasta 500

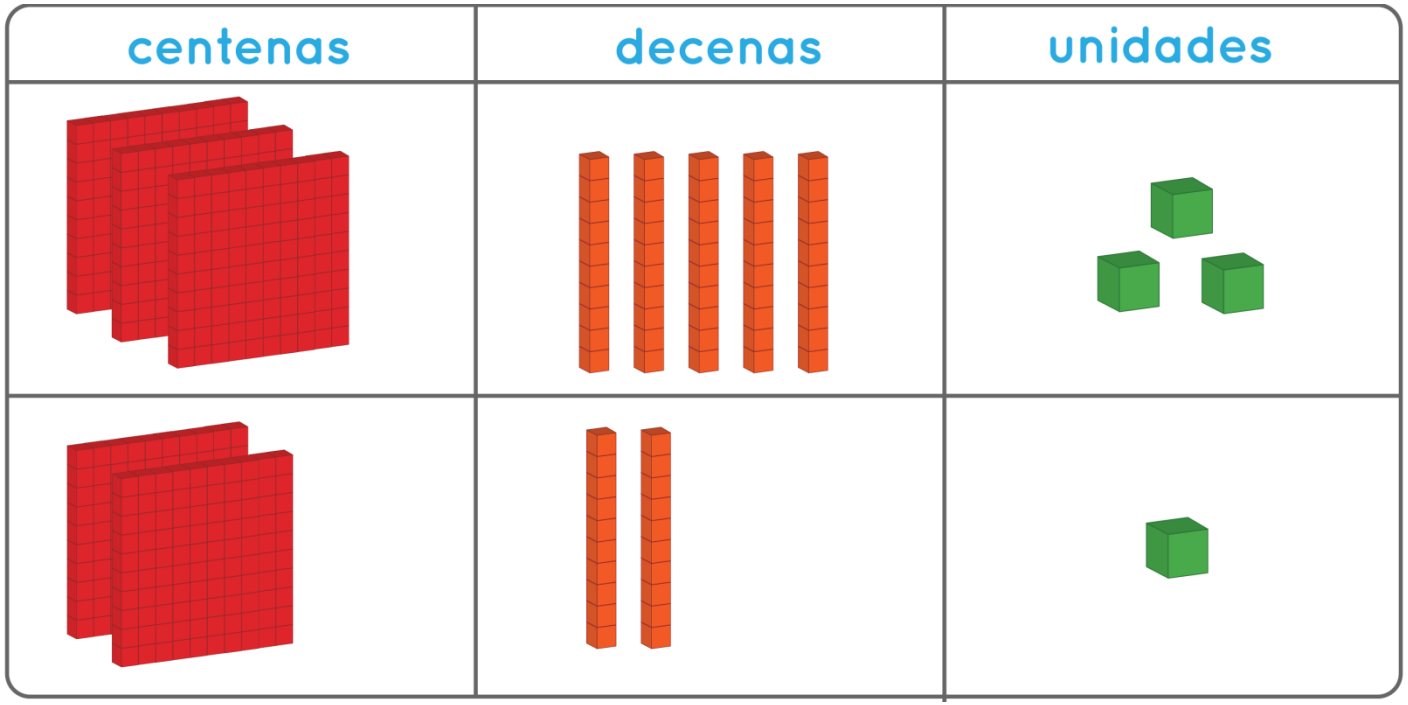

Primero suma las **unidades**

Luego las **decenas**

$$\begin{array}{r} 353 \\ +221 \\ \hline 74 \end{array}$$

Suma simple hasta 1000

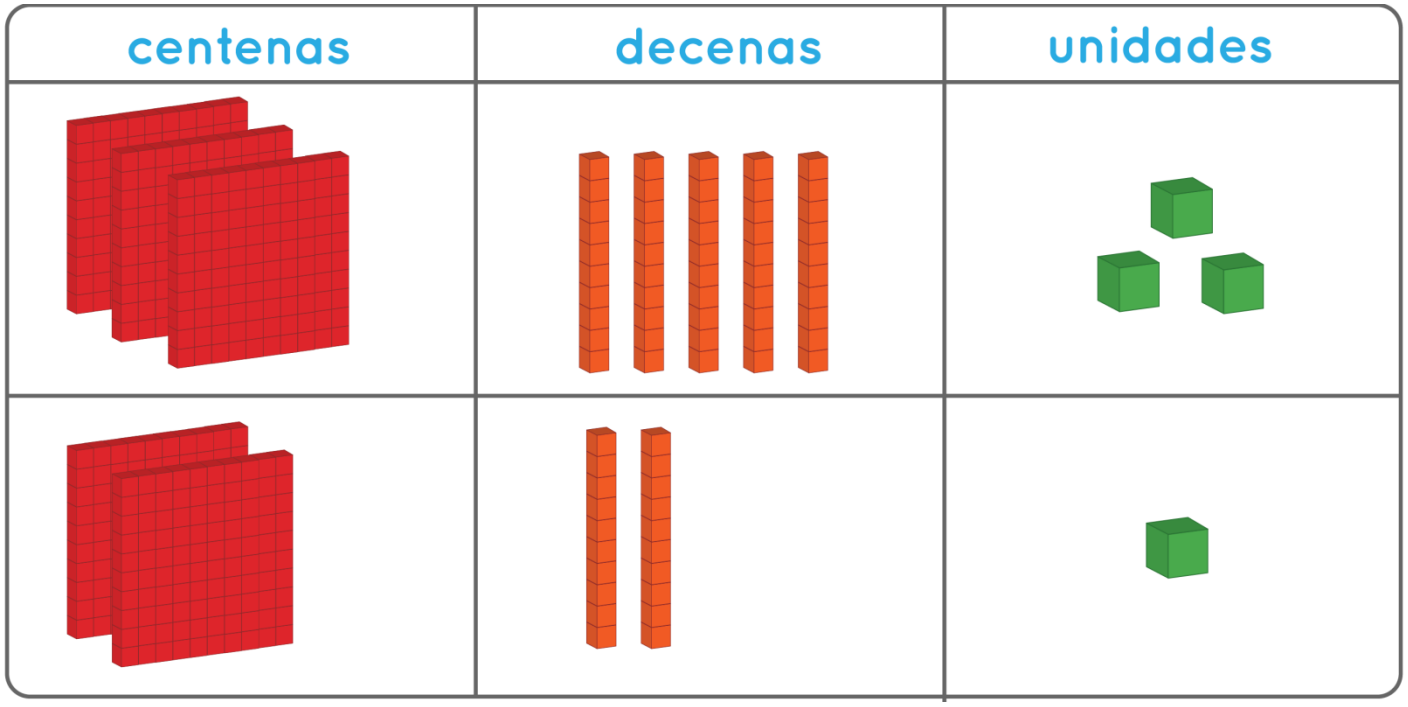

Primero suma las **unidades**

Luego las **decenas**

Finalmente las **centenas**

$$\begin{array}{r} 353 \\ +221 \\ \hline 574 \end{array}$$

Resta simple hasta 500

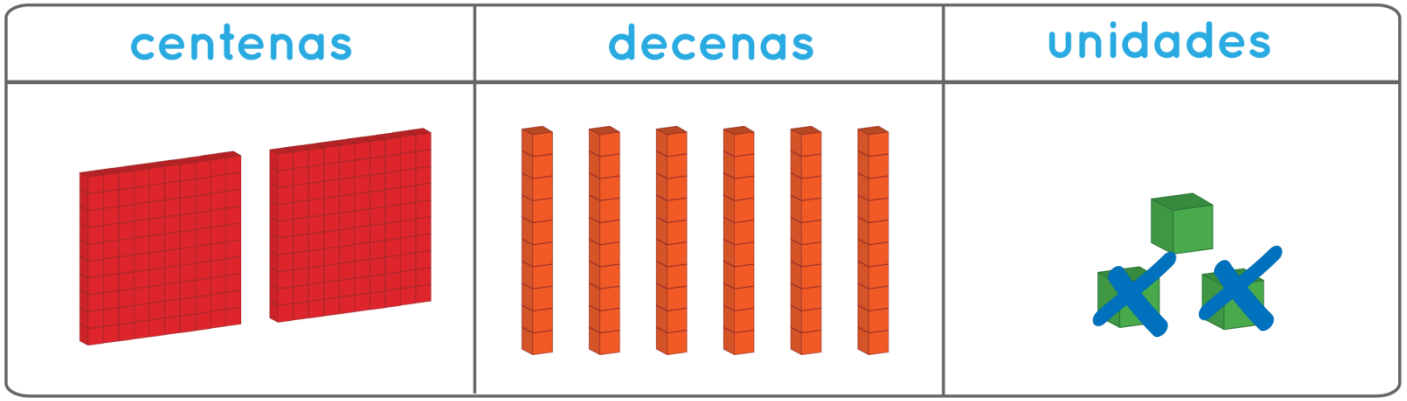

Primero resta las **unidades**

$$\begin{array}{r} 263 \\ -\ 132 \\ \hline 1 \end{array}$$

Resta simple hasta 1000

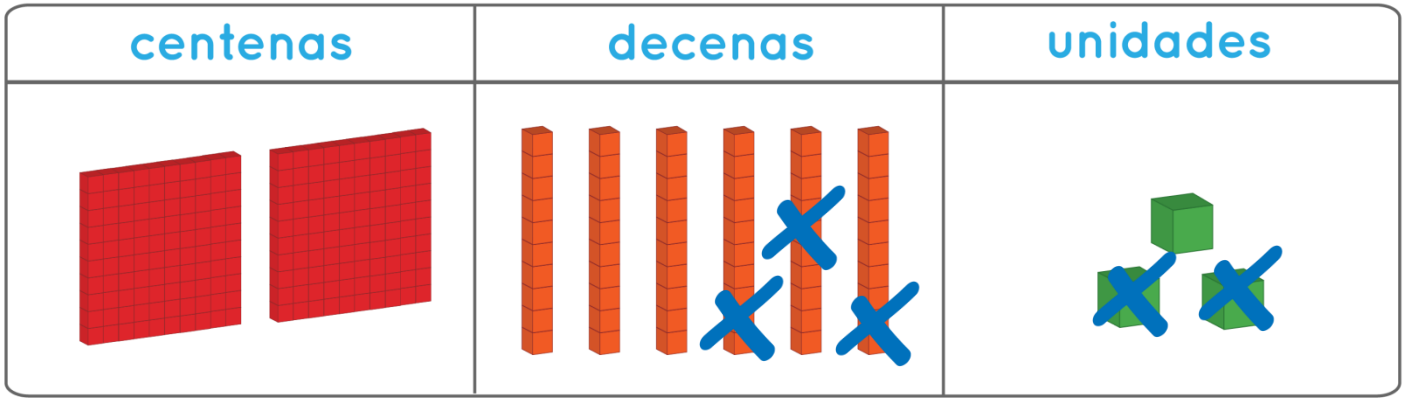

Primero resta las **unidades**

Luego las **decenas**

$$\begin{array}{r} 263 \\ -\ 132 \\ \hline 31 \end{array}$$

Resta simple hasta 500

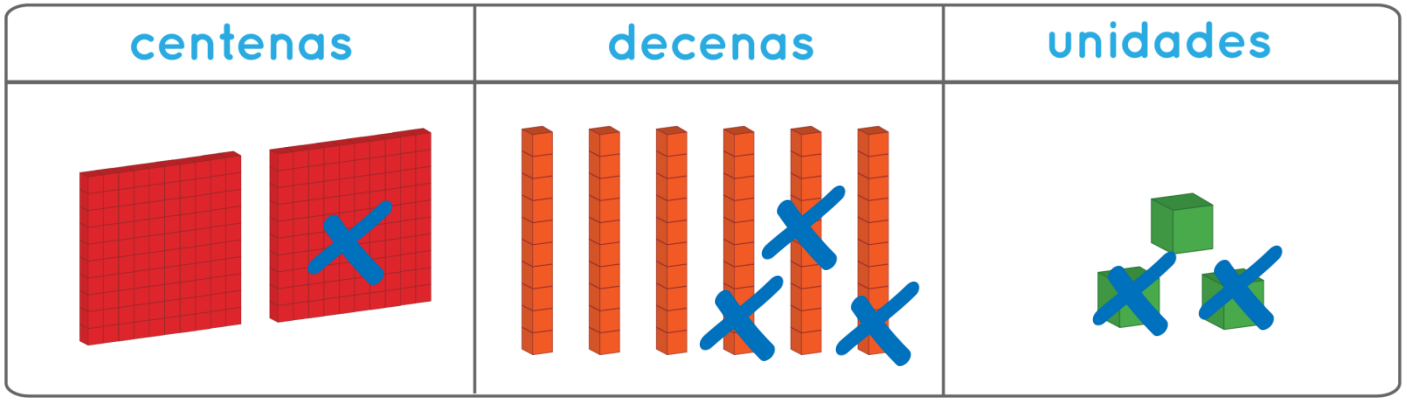

Primero resta las **unidades**

Luego las **decenas**

Finalmente las **centenas**

$$\begin{array}{r} 263 \\ -\ 132 \\ \hline 131 \end{array}$$

¿cómo le fue?

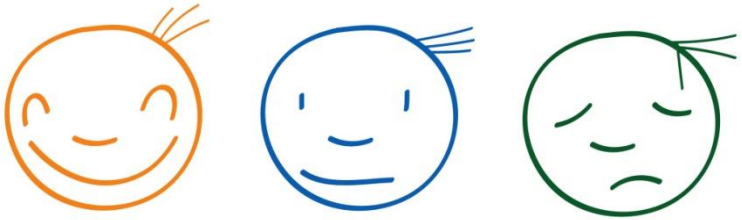