U.T.P.

GUÍA N°2 DE GEOMETRÍA.
SEMANA 2

Nombres:	Apellidos:	Curso: 6°	FECHA:
. . . . .	. . . . .	.....	.....

Tiempo considerado: 40 minutos.

I.- Encuentre la medida del ángulo complementario, para cada ángulo dado (como ecuaciones simples).

A) 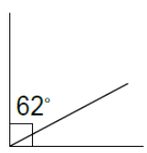	**B)** 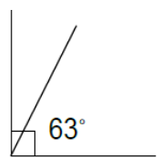	**C)** 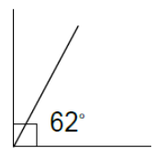
D) 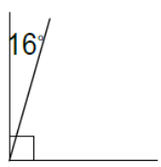	**E)** 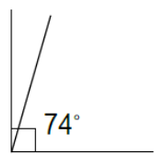	**F)** 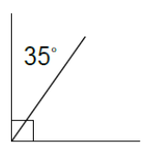
G) 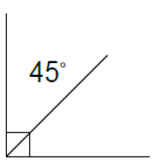	**H)** 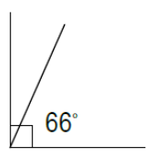	**I)** 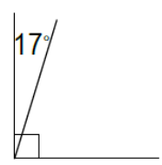
J) 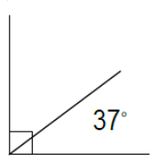	**K)** 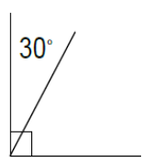	**L)** 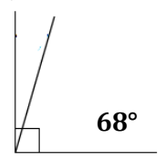